WORKSHEET FOR STD(VI) S.ST.

Answer these questions:-

1. **What are celestial bodies?**

2. **Name the three armed forces of India. Who is the supreme commander of the armed forces?**

3. **Between which two parallels does the tropical zone lie?**

4.

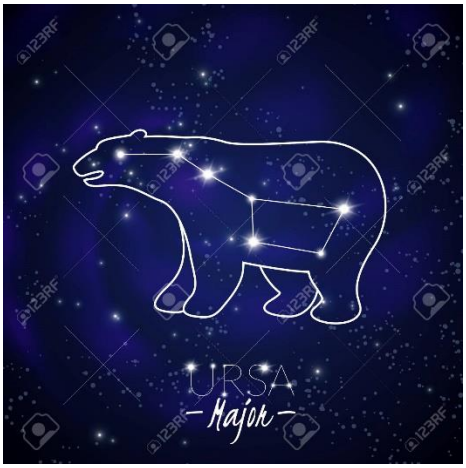

What is a constellation? Label the following constellation

_____

5. **What is a galaxy? our sun belongs to which galaxy?**

6. **Name the star closest to the solar system.**

7. **Who was the first man to walk on the moon & when?**

8. **Who elects the member of Rajya Sabha & for how long?**

9. **How does nature maintain balance in a forest?**

10. **Why is Neptune the coldest planet?**

11.

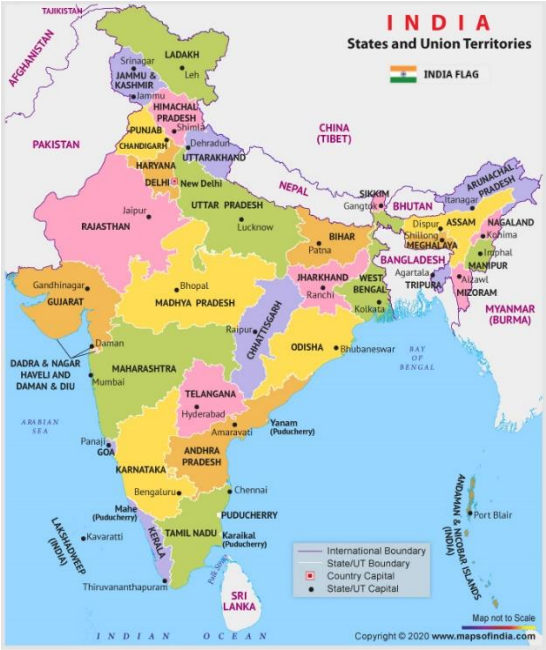

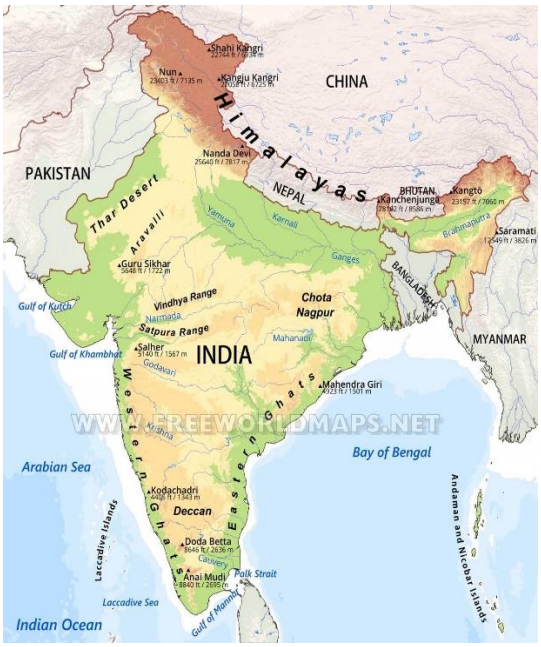

Write 3 differences between physical & political map. Identify each type of map below :

_____ _____

12. What are the three important features of a map.

13. What is a globe?

14. Mention any five of our fundamental rights.

15. Why does a country need constitution?

16. What is the north line on a map? Draw & show it.

17.

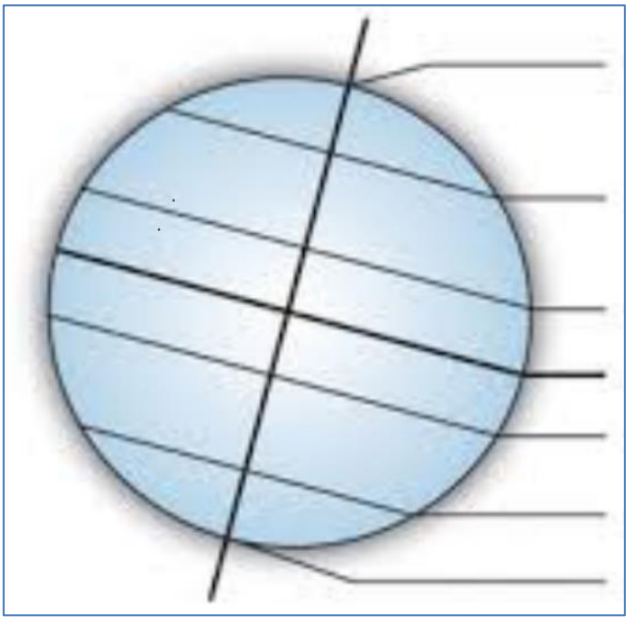

Label the 5 important parallels and the 2 poles in the globe below :

18.

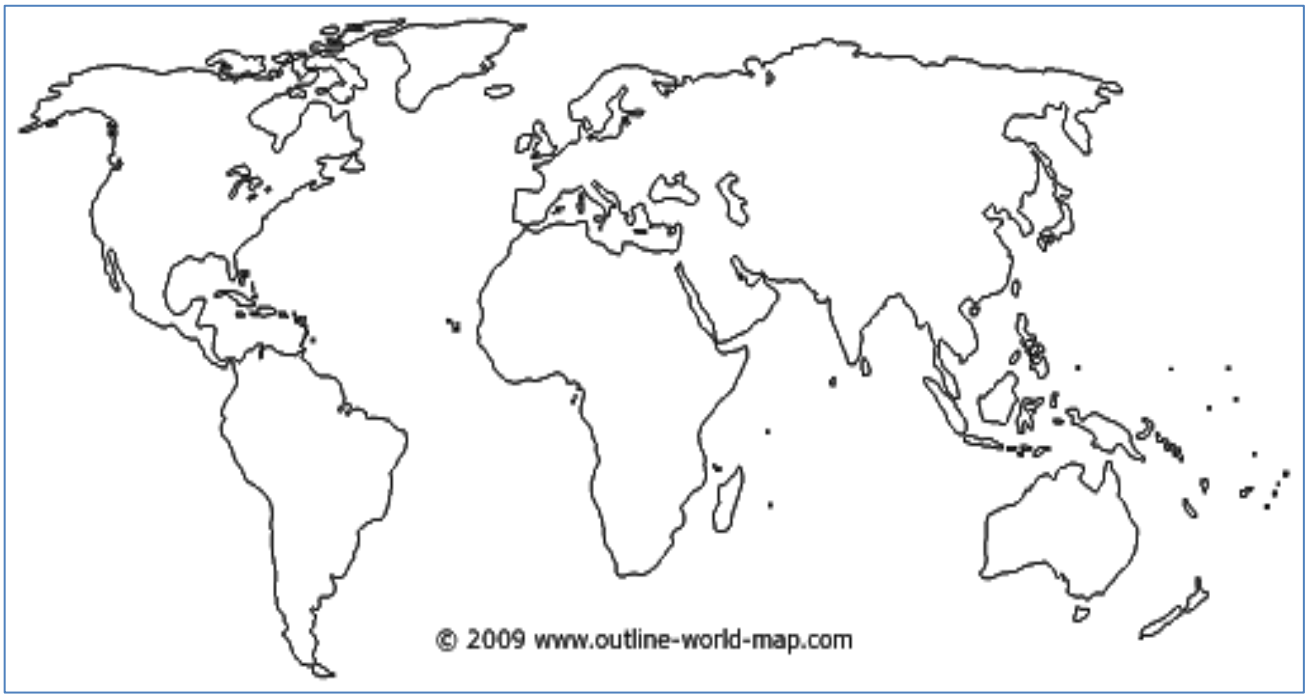

In the given world outline map :

a. Label any 3 continents

b. Label any 3 oceans and

c. Draw the 0°meridian.

19. **Draw the solar system and show all 8 planets with their elliptical orbits.**

20. **Draw a table showing the number of moons on EARTH,NEPTUNE,JUPITER,VENUS & SATURN.**

21 How does saving electricity help reduce pollution?

22. **Write about three harmful effects of deforestation.**

23. **What should be done to help people in a flood -hit area?**

24. **What are the names for Ganges & Brahmaputra in Bangladesh?**

25. **'India is a secular country'. What does it mean?**